Chapter 3

Topic: Introduction to Bronsted-Lowry Acids and Bases
Section 3.1
Difficulty Level: Easy

1.

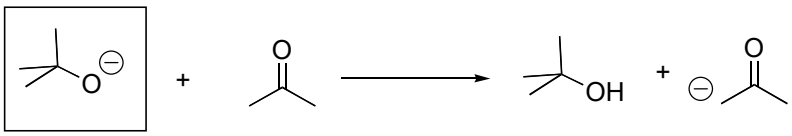

Is the indicated compound acting an acid or a base in the following reaction?

A. Acid
B. Base
C. Neither
Ans: B

Topic: Introduction to Bronsted-Lowry Acids and Bases
Section 3.1
Difficulty Level: Easy

2.

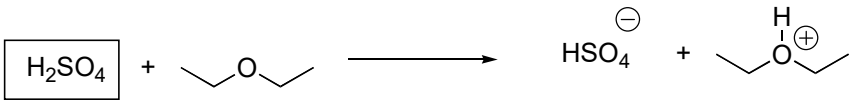

Is the indicated compound acting an acid or a base in the following reaction?

A. Acid
B. Base
C. Neither
Ans: A

Topic: Introduction to Bronsted-Lowry Acids and Bases
Section 3.1
Difficulty Level: Easy

3.

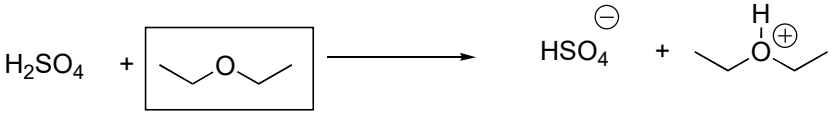

Is the indicated compound acting an acid or a base in the following reaction?

A. Acid
B. Base
C. Neither
Ans: B

Topic: Introduction to Bronsted-Lowry Acids and Bases
Section 3.1
Difficulty Level: Easy

Full download all chapters instantly please go to Solutions Manual, Test Bank site: TestBankLive.com

4.

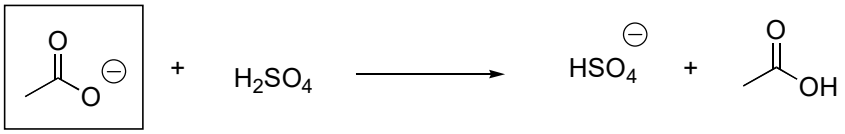

Is the indicated compound acting an acid or a base in the following reaction?

A. Acid
B. Base
C. Neither
Ans: B

Topic: Introduction to Bronsted-Lowry Acids and Bases
Section 3.1
Difficulty Level: Easy

5.

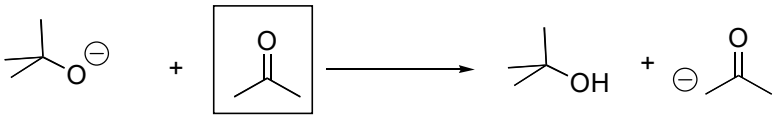

Is the indicated compound acting an acid or a base in the following reaction?

A. Acid
B. Base
C. Neither
Ans: A

Topic: Introduction to Bronsted-Lowry Acids and Bases
Section 3.1
Difficulty Level: Medium

6. Provide a definition of a Bronsted-Lowry acid.
Ans: A Bronsted-Lowry acid is a proton donor

Topic: Introduction to Bronsted-Lowry Acids and Bases
Section 3.1
Difficulty Level: Medium

7. What is the conjugate base of the following acid?
H_2O
Ans: HO^-

Topic: Introduction to Bronsted-Lowry Acids and Bases
Section 3.1
Difficulty Level: Medium

8. What is the conjugate base of the following acid?
NH_4^+
Ans: NH_3

Topic: Introduction to Bronsted-Lowry Acids and Bases
Section 3.1
Difficulty Level: Easy

9. Which of the following is the conjugate base of the following acid?

$\overset{\oplus}{SH_3}$

A. SH_2 B. SH_3 C. $\overset{\ominus}{SH_2}$ D. $\overset{\ominus}{OH}$

Ans: A

Topic: Introduction to Bronsted-Lowry Acids and Bases
Section 3.1
Difficulty Level: Easy

10. Which of the following is the conjugate acid of the following base?

$\overset{\ominus}{NH_2}$

A. $\overset{\oplus}{NH_4}$ B. $\overset{\oplus}{NH_3}$ C. NH_3 D. NH^{-2}

Ans: C

Topic: Introduction to Bronsted-Lowry Acids and Bases
Section 3.1
Difficulty Level: Medium

11. What is an ionic reaction?

Ans: It is a reaction in which ions participate as the reactants.

Topic: Curved Arrow Notation
Section 3.2
Difficulty Level: Hard

12.

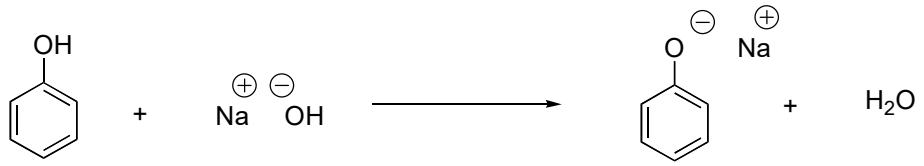

In the following reaction, identify the acid and base as well as the conjugate acid and base.

Ans: Acid, Base, Conjugate Base, Conjugate Acid

Topic: Curved Arrow Notation

Section 2
Difficulty Level: Easy

13.

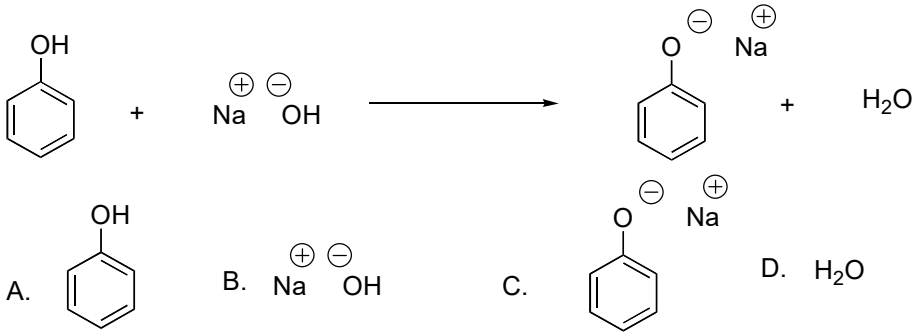

Which is the conjugate acid in the following reaction?

Ans: D

Topic: Curved Arrow Notation
Section 2
Difficulty Level: Easy

14.

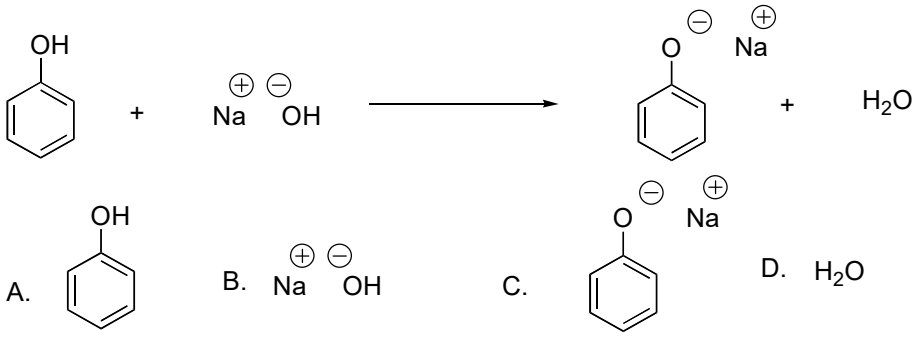

Which is the conjugate base in the following reaction?

Ans: C

Topic: Curved Arrow Notation
Section 2
Difficulty Level: Medium

15.

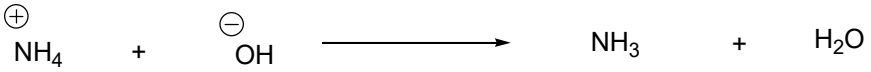

Draw arrows to indicate the movement of electrons in the following reaction.

Ans: 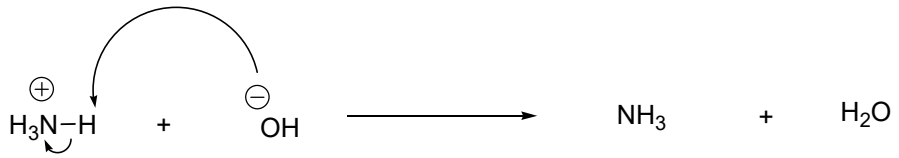

Topic: Curved Arrow Notation
Section 2
Difficulty Level: Medium

16.

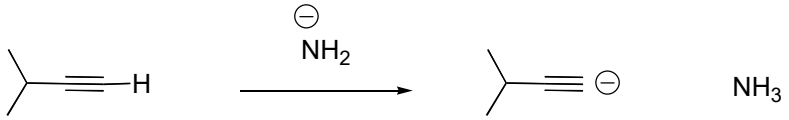

Draw arrows to indicate the movement of electrons in the following reaction.

Ans: 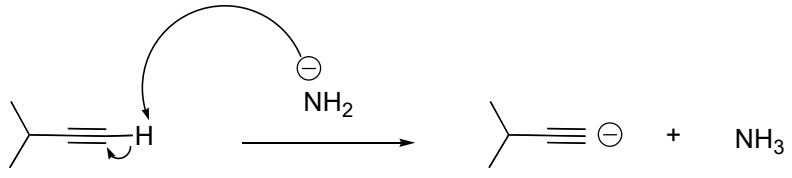

Topic: Curved Arrow Notation
Section 2
Difficulty Level: Easy

17.

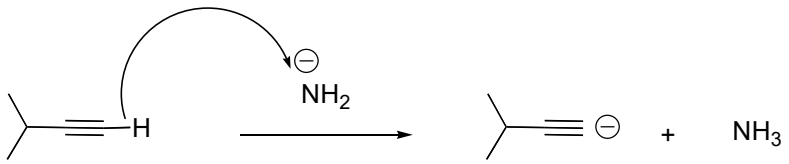

What is wrong with the following arrow?

A. It should start on the alkyne carbon.
B. It should start on a hydrogen attached to the nitrogen.
C. It should start on the anion on nitrogen, end at the H on the alkyne, and a second arrow should start at the bond between the C and H on the alkyne and end on the terminal carbon of the alkyne.
D. There should be two arrows – one from nitrogen and one from the alkyne carbon.
Ans: C

Topic: Curved Arrow Notation
Section 2
Difficulty Level: Hard

18.

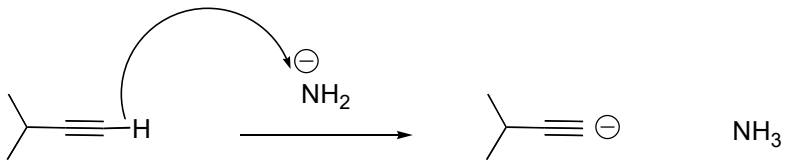

What is wrong with the following arrow? Please draw the correct mechanism.

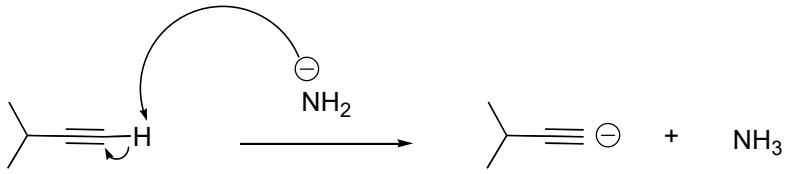

Ans: The arrow is going the wrong direction. It should start at the source of electron density, as in the following:

Topic: Curved Arrow Notation
Section 2
Difficulty Level: Medium

19.

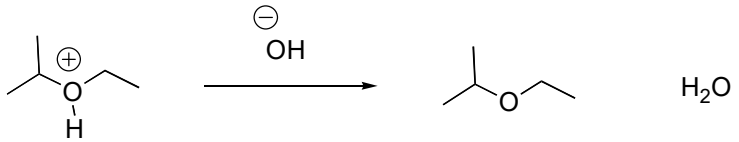

Identify the acid and the base and draw the mechanism.

Ans:

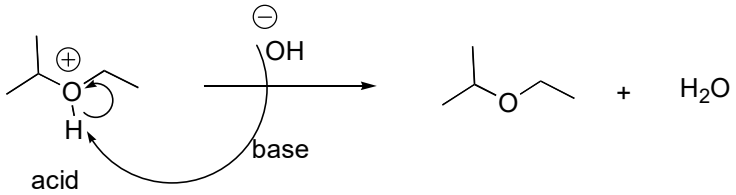

Topic: Curved Arrow Notation
Section 2
Difficulty Level: Medium

20.

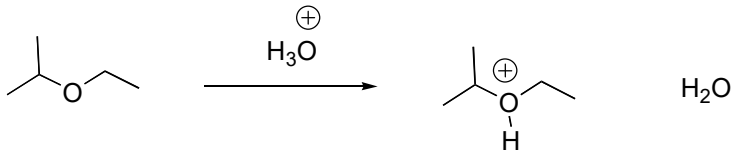

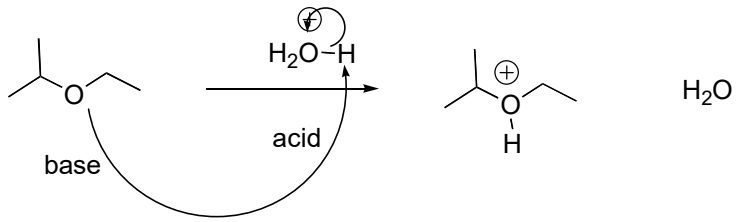

Identify the acid and the base and draw the mechanism.

Ans:

Topic: Curved Arrow Notation
Section 2
Difficulty Level: Medium

21.

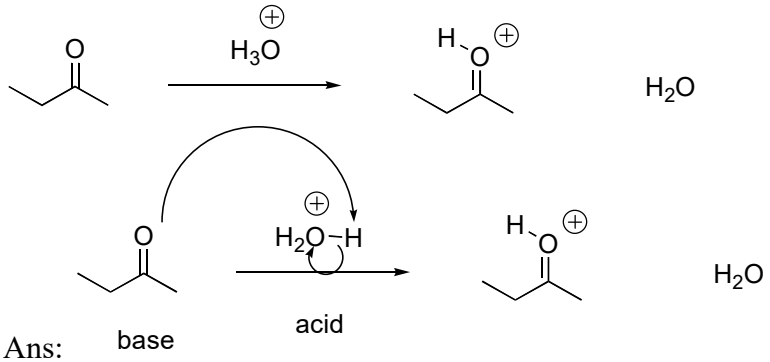

Identify the acid and the base and draw the mechanism.

Ans:

Topic: Curved Arrow Notation
Section 2
Difficulty Level: Hard

22.

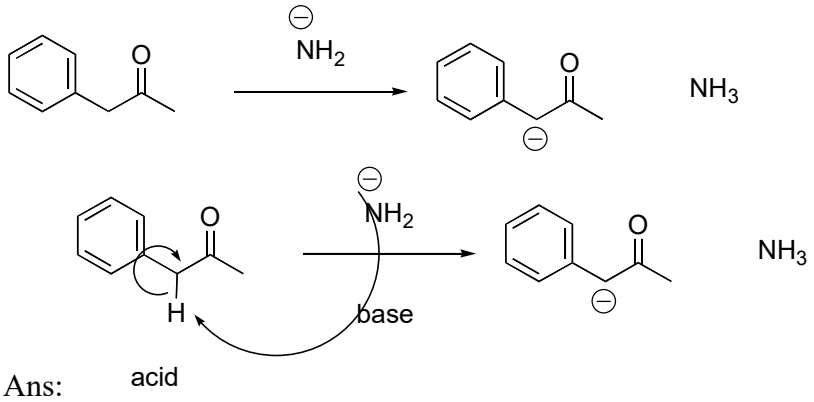

Identify the acid and the base and draw the mechanism.

Ans:

Topic: Curved Arrow Notation
Section 2
Difficulty Level: Medium

23.

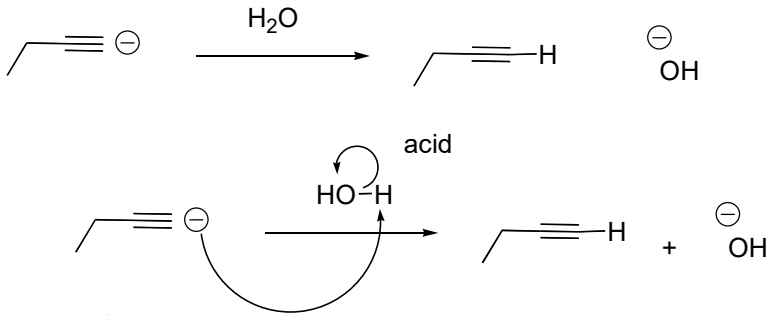

Identify the acid and the base and draw the mechanism.

Ans:

Topic: Quantitative Bronsted-Lowry Acidity
Section 3
Difficulty Level: Easy

24. Which of the following is the most acidic?

A. HCl B. $Cl^{\ominus}$ C. H_2O D. NH_3

Ans: A

Topic: Quantitative Bronsted-Lowry Acidity
Section 3
Difficulty Level: Easy

25. Which of the following is the most acidic?

A. 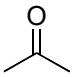
B. 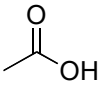
C. 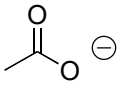
D. NH_3

Ans: B

Topic: Quantitative Bronsted-Lowry Acidity
Section 3
Difficulty Level: Easy

26. Which of the following is most basic?

A. HCl B. $Cl^{\ominus}$ C. H_2O D. NH_3

Ans: D

Topic: Quantitative Bronsted-Lowry Acidity
Section 3

Difficulty Level: Easy

27. Which of the following is the most basic?

A. 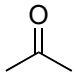

B. 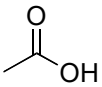

C. 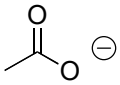

D. NH_3

Ans: D

Topic: Quantitative Bronsted-Lowry Acidity
Section 3
Difficulty Level: Medium

28.

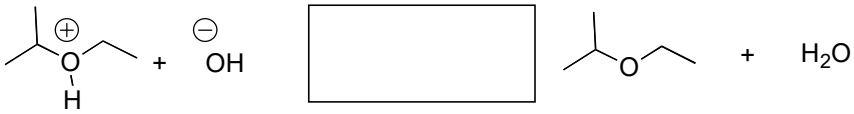

Which side will the following acid-base reaction favor?

A. The right
B. The left
C. Neither
Ans: A

Topic: Quantitative Bronsted-Lowry Acidity
Section 3
Difficulty Level: Medium

29.

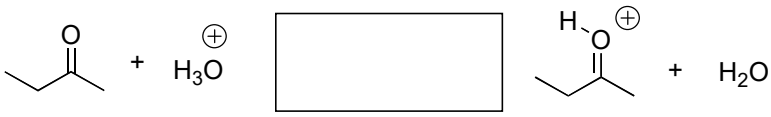

Which side will the following acid-base reaction favor?

A. The right
B. The left
C. Neither
Ans: B

Topic: Quantitative Bronsted-Lowry Acidity
Section 3
Difficulty Level: Medium

30.

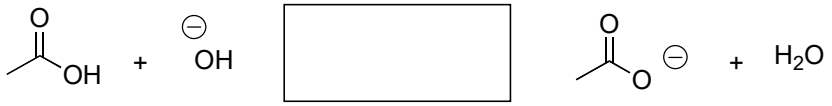

Which side will the following acid-base reaction favor?

A. The right
B. The left
C. Neither
Ans: A

Topic: Quantitative Bronsted-Lowry Acidity
Section 3
Difficulty Level: Hard

31. Provide the correct K_{eq} for the following reaction.

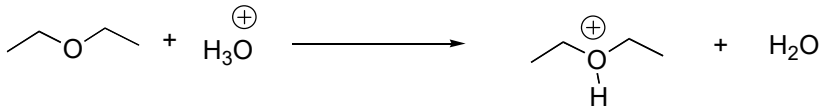

K_{eq} =

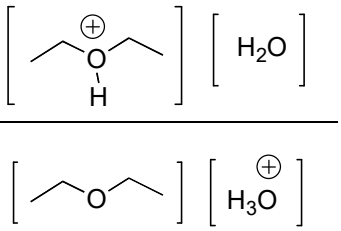

Ans:

Topic: Quantitative Bronsted-Lowry Acidity
Section 3
Difficulty Level: Medium

32.

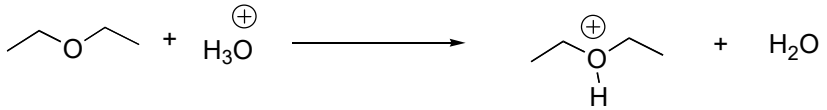

Which of the following is the correct K_{eq} for the following reaction?

A. 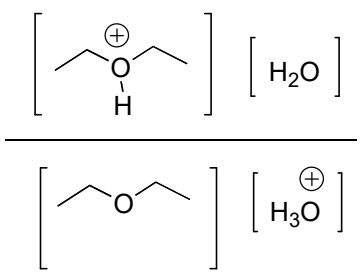

B. 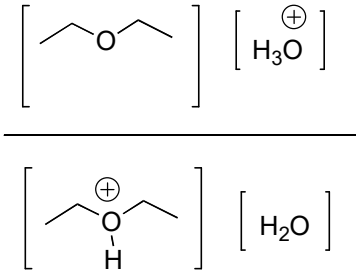

C. 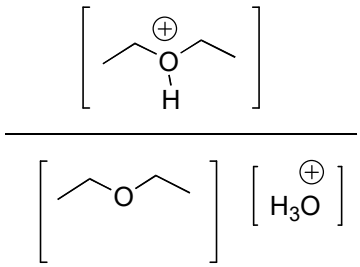

D. 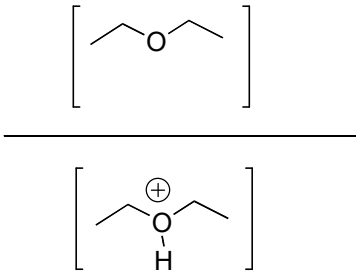

Ans: A

Topic: Quantitative Bronsted-Lowry Acidity
Section 3
Difficulty Level: Medium

33. What is the difference between Ka and pKa?
Ans: pKa = -logKa

Topic: Quantitative Bronsted-Lowry Acidity
Section 3
Difficulty Level: Medium

34.

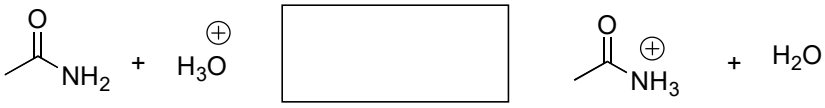

Which side will the following acid-base reaction favor?

A. The right
B. The left
C. Neither
Ans: A

Topic: Quantitative Bronsted-Lowry Acidity
Section 3
Difficulty Level: Medium

35.

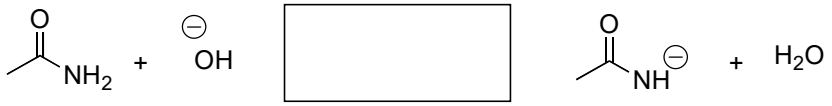

Which side will the following acid-base reaction favor?

A. The right
B. The left
C. Neither
Ans: A

Topic: Quantitative Bronsted-Lowry Acidity
Section 3
Difficulty Level: Medium

36.

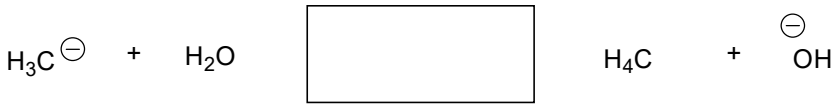

Which side will the following acid-base reaction favor?

A. The right
B. The left
C. Neither
Ans: A

Topic: Quantitative Bronsted-Lowry Acidity
Section 3
Difficulty Level: Medium

37.

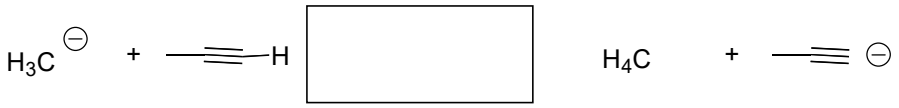

Which side will the following acid-base reaction favor?

A. The right
B. The left
C. Neither
Ans: A

Topic: Qualitative Bronsted-Lowry Acidity
Section 4
Difficulty Level: Easy

38. Which of the following is the strongest acid?

A. HF
B. HBr
C. HCl
D. HI

Ans: D

Topic: Qualitative Bronsted-Lowry Acidity
Section 4
Difficulty Level: Easy

39. Which of the following is the strongest acid?

A. HOMe
B. HSMe
C. HSeMe
D. HTeMe

Ans: D

Topic: Qualitative Bronsted-Lowry Acidity
Section 4
Difficulty Level: Easy

40. Which of the following is the strongest acid?

A. 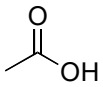

B. 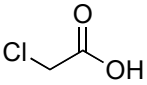

C. 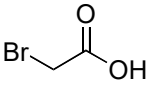

D. 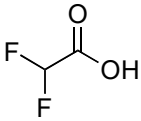

Ans: D

Topic: Qualitative Bronsted-Lowry Acidity
Section 4
Difficulty Level: Easy

41. Which of the following is the strongest acid?

A. 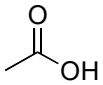

B. 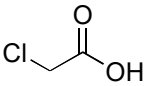

C. 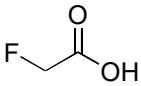

D. 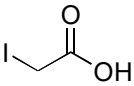

Ans: C

Topic: Qualitative Bronsted-Lowry Acidity
Section 4
Difficulty Level: Easy

42. Which of the following indicated H's is the most acidic?

A. 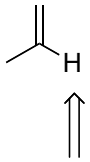

B. 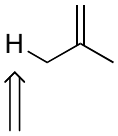

C. 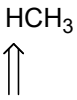

D. 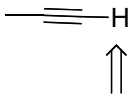

Ans: D

Topic: Qualitative Bronsted-Lowry Acidity
Section 4
Difficulty Level: Medium

43. What are two factors that influence the acidity of a compound?

Ans: 1. Type of atom charge is on, 2. Resonance of the conjugate base anion, 3. Inductive effect, 4. Hybridization of the orbital

Topic: Qualitative Bronsted-Lowry Acidity
Section 4
Difficulty Level: Easy

44.

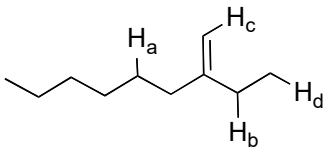

Identify the most acidic proton on the following compound.

A. Ha
B. Hb
C. Hc
D. Hd

Ans: B

Topic: Qualitative Bronsted-Lowry Acidity
Section 4
Difficulty Level: Easy

45.

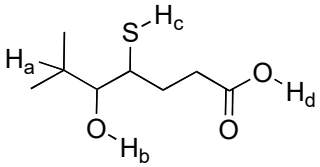

Identify the most acidic proton on the following compound.

A. Ha
B. Hb
C. Hc
D. Hd

Ans: D

Topic: Qualitative Bronsted-Lowry Acidity
Section 4
Difficulty Level: Hard

46. Why is acetic acid more acidic than ethanol when the acidic proton in both cases is attached to oxygen?

Ans: The conjugate base of acetic acid has resonance delocalization of the anion, which is not the case in the conjugate base of ethanol.

Topic: Position of Equilibrium
Section 5
Difficulty Level: Easy

47.

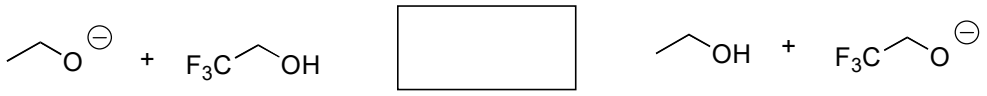

Predict the position of equilibrium for the following reaction.

A. To the left
B. To the right
C. No reaction
Ans: B

Topic: Position of Equilibrium
Section 5
Difficulty Level: Easy

48.

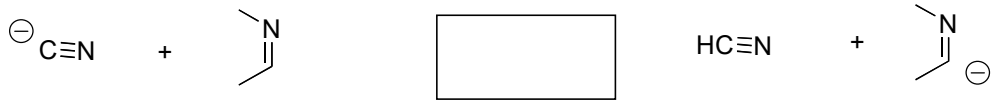

Predict the position of equilibrium for the following reaction.

A. To the left
B. To the right
C. No reaction
Ans: A

Topic: Position of Equilibrium
Section 5
Difficulty Level: Easy

49.

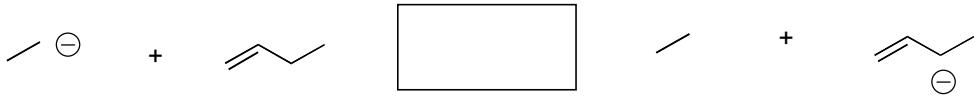

Predict the position of equilibrium for the following reaction.

A. To the left
B. To the right
C. No reaction
Ans: B

Topic: Position of Equilibrium
Section 5
Difficulty Level: Easy

50.

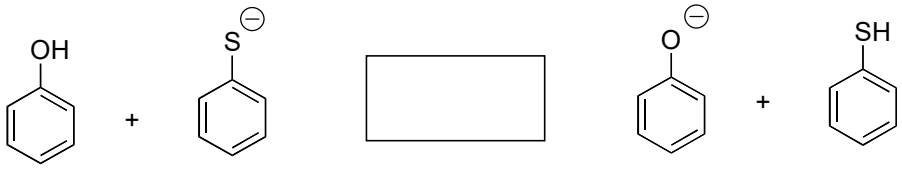

Predict the position of equilibrium for the following reaction.

A. To the left
B. To the right
C. No reaction
Ans: A

Topic: Position of Equilibrium
Section 5
Difficulty Level: Easy

51.

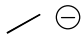

Could water protonate the following compound?

A. Yes
B. No
Ans: A

Topic: Position of Equilibrium
Section 5
Difficulty Level: Easy

52.

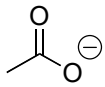

Could water protonate the following compound?

A. Yes
B. No
Ans: B

Topic: Position of Equilibrium
Section 5
Difficulty Level: Easy

53.

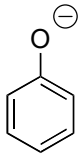

Could water protonate the following compound?

A. Yes
B. No
Ans: B

Topic: Position of Equilibrium
Section 5
Difficulty Level: Easy

54. Could water protonate the following compound?
$HOSO_3^-$

A. Yes
B. No
Ans: A

Topic: Position of Equilibrium
Section 5
Difficulty Level: Easy

55. Could hydroxide deprotonate CH_4?

A. Yes
B. No
Ans: B

Topic: Position of Equilibrium
Section 5
Difficulty Level: Easy

56.

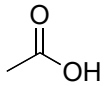

Could hydroxide deprotonate the following compound?

A. Yes
B. No
Ans: A

Topic: Position of Equilibrium
Section 5
Difficulty Level: Easy

57. Could ammonia (NH_3) deprotonate CH_4?

A. Yes
B. No
Ans: B

Topic: Position of Equilibrium
Section 5
Difficulty Level: Easy

58.

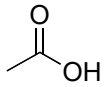

Could ammonia (NH_3) deprotonate the following compound?

A. Yes
B. No
Ans: A

Topic: Position of Equilibrium
Section 5
Difficulty Level: Easy

59. Could the amide anion ($^-NH_2$) deprotonate CH_4?

A. Yes
B. No
Ans: B

Topic: Position of Equilibrium
Section 5
Difficulty Level: Easy

60.

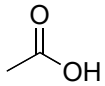

Could the amide anion ($^-NH_2$) deprotonate the following compound?

A. Yes
B. No
Ans: A

Topic: Choice of Solvent
Section 6
Difficulty Level: Easy

61.

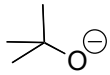

Can this base exist in water?

A. Yes
B. No
Ans: B

Topic: Choice of Solvent
Section 6
Difficulty Level: Easy

62. Can this base exist in water?

Na_2CO_3

A. Yes
B. No
Ans: B

Topic: Choice of Solvent
Section 6
Difficulty Level: Easy

63.

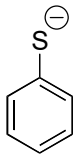

Can this base exist in water?

A. Yes
B. No
Ans: A

Topic: Choice of Solvent
Section 6
Difficulty Level: Easy

64. Can this base exist in water?

Et_3N

A. Yes
B. No
Ans: A

Topic: Choice of Solvent
Section 6
Difficulty Level: Easy

65.

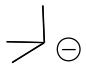

Can this base exist in water?

A. Yes
B. No
Ans: B

Topic: Choice of Solvent
Section 6
Difficulty Level: Hard

66. Explain the leveling effect.

Ans: The leveling effect says that the strongest acid or base you can have in a given solvent is the protonated version of that solvent (for acids) or the deprotonated version of that solvent (for bases).

Topic: Choice of Solvent
Section 6
Difficulty Level: Medium

67. What is the strongest base that can exist in water?

Ans: Hydroxide

Topic: Choice of Solvent
Section 6
Difficulty Level: Easy

68.

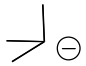

Can this base exist in hexane?

A. Yes
B. No
Ans: A

Topic: Choice of Solvent
Section 6
Difficulty Level: Easy

69.

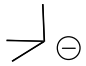

Can this base exist in liquid ammonia?

A. Yes
B. No
Ans: B

Topic: Counterions

Section 8
Difficulty Level: Medium

70. What is a cation?

Ans: A positively charged ion.

Topic: Counterions
Section 8
Difficulty Level: Easy

71. What is the counterion to methoxide in the following compound?
NaOMe
A. Na^+
B. O
C. Me
D. OMe
Ans: A

Topic: Counterions
Section 8
Difficulty Level: Easy

72. What is the counterion of iodide in the following compound?
AgI
A. I
B. Ag^+
C. gI
D. AI
Ans: B

Topic: Counterions
Section 8
Difficulty Level: Easy

73.

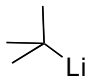

What is the counterion of the t-butyl carbanion in the following compound?

A. tert-butyl
B. C
C. Li^+
D. H
Ans: C

Topic: Counterions
Section 8

Difficulty Level: Easy

74.

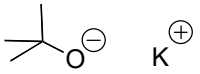

What is the counterion of t-butoxide in the following compound?

A. K^+
B. O
C. tert-butoxide
D. tert-butyl
Ans: A

Topic: Lewis Acids and Bases
Section 9
Difficulty Level: Easy

75.

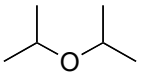

Into which of the following categories does the following compound belong?

A. Bronsted-Lowry Acid
B. Bronsted-Lowry Base
C. Lewis Acid
D. Lewis Base

Ans: D and B

Topic: Lewis Acids and Bases
Section 9
Difficulty Level: Easy

76. Into which of the following categories does the following compound belong?
BF_3

A. Bronsted-Lowry Acid
B. Bronsted-Lowry Base
C. Lewis Acid
D. Lewis Base

Ans: C

Topic: Lewis Acids and Bases
Section 9
Difficulty Level: Easy

77. Into which of the following categories does the following compound belong?
GaF_3

A. Bronsted-Lowry Acid
B. Bronsted-Lowry Base
C. Lewis Acid
D. Lewis Base

Ans: C

Topic: Lewis Acids and Bases
Section 9
Difficulty Level: Easy

78.

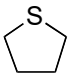

Into which of the following categories does the following compound belong?

A. Bronsted-Lowry Acid
B. Bronsted-Lowry Base
C. Lewis Acid
D. Lewis Base

Ans: D and B

Topic: Lewis Acids and Bases
Section 9
Difficulty Level: Easy

79. Into which of the following categories does the following compound belong?

Me_3P

A. Bronsted-Lowry Acid
B. Bronsted-Lowry Base
C. Lewis Acid
D. Lewis Base
Ans: D

Topic: Lewis Acids and Bases
Section 9
Difficulty Level: Easy

80.

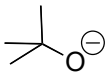

Which is the best descriptor for the following compound?

A. Bronsted-Lowry Acid
B. Bronsted-Lowry Base
C. Lewis Acid
D. Lewis Base

Ans: B

Topic: Lewis Acids and Bases
Section 9
Difficulty Level: Easy

81.

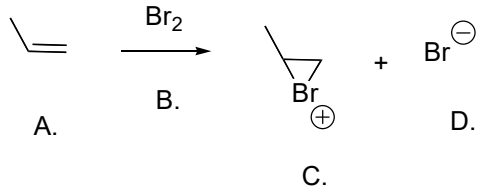

Identify the Lewis acid in the following reaction.

Ans: B

Topic: Lewis Acids and Bases
Section 9
Difficulty Level: Easy

82.

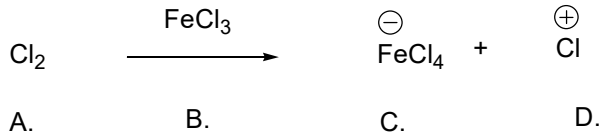

Identify the Lewis acid in the following reaction.

Ans: B

Topic: Lewis Acids and Bases
Section 9
Difficulty Level: Easy

83.

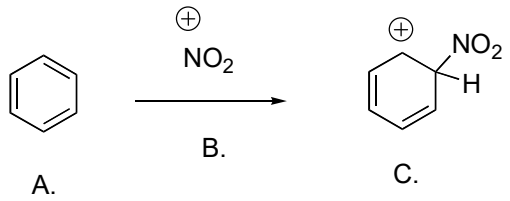

Identify the Lewis acid in the following reaction.

Ans: B

Topic: Lewis Acids and Bases
Section 9
Difficulty Level: Easy

84.

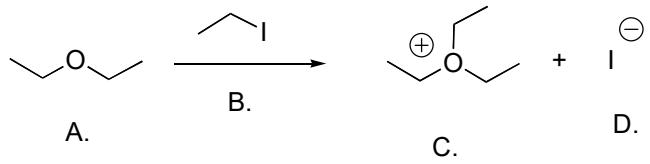

Identify the Lewis base in the following reaction.

Ans: A

Topic: Lewis Acids and Bases

Section 9
Difficulty Level: Easy

85.

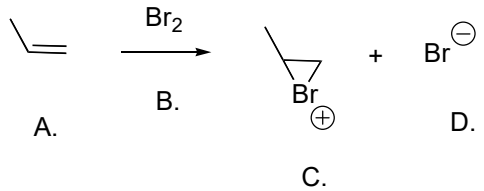

Identify the Lewis base in the following reaction.

Ans: A

Topic: Lewis Acids and Bases
Section 9
Difficulty Level: Easy

86.

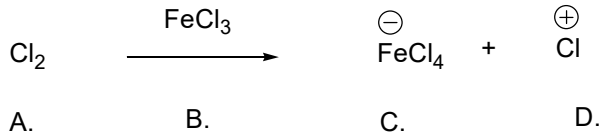

Identify the Lewis base in the following reaction.

Ans: A

Topic: Lewis Acids and Bases
Section 9
Difficulty Level: Easy

87.

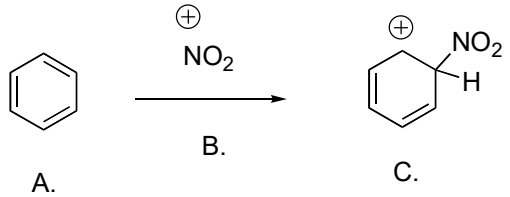

Identify the Lewis base in the following reaction.

Ans: A

Topic: Lewis Acids and Bases
Section 9
Difficulty Level: Medium

88.

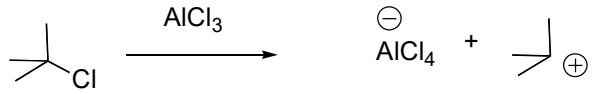

In the following reaction, identify the Lewis acid and the Lewis base.

Ans: 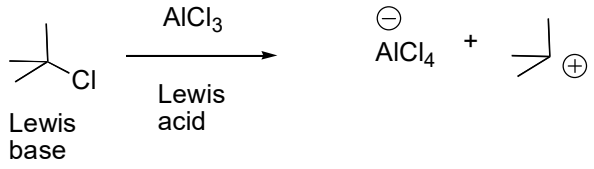

Topic: Lewis Acids and Bases
Section 9
Difficulty Level: Hard

89.

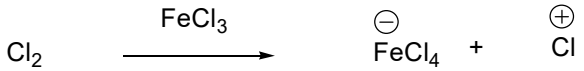

For the following reaction, draw the mechanism.

Ans: 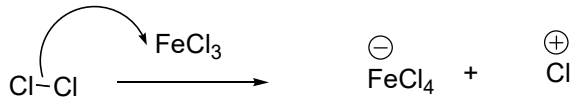

Topic: Lewis Acids and Bases
Section 9
Difficulty Level: Hard

90.

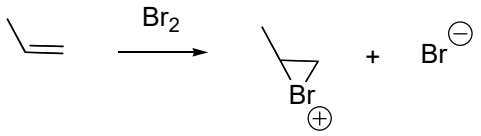

For the following reaction, draw the mechanism.

Ans: 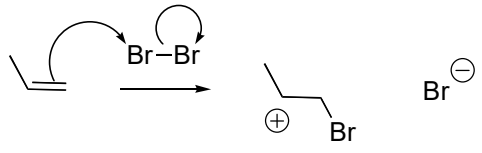

Topic: Lewis Acids and Bases
Section 9
Difficulty Level: Hard

91.

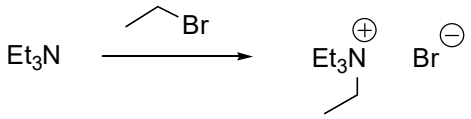

For the following reaction, draw the mechanism.

Ans:

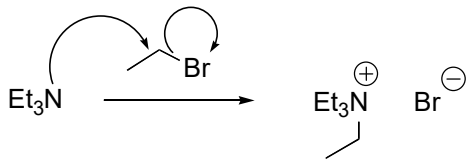

Full download all chapters instantly please go to Solutions Manual, Test Bank site: TestBankLive.com